Name_____

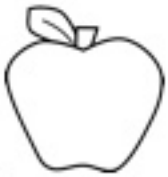

How Many Apples?

Count the pictures and circle the number.

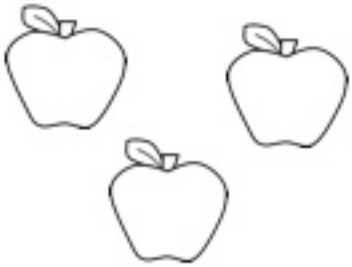 2 3 4	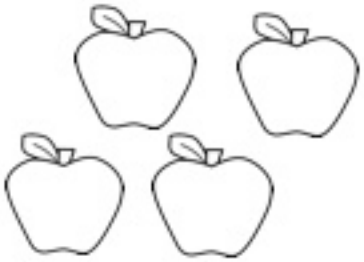 4 5 2	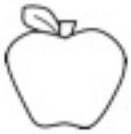 1 2 3
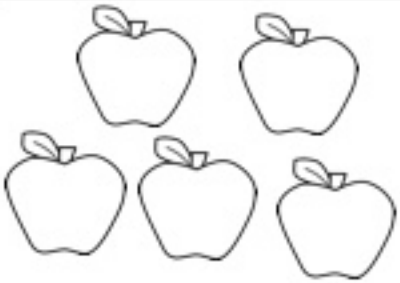 3 4 5	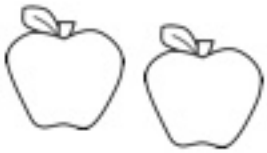 1 2 3	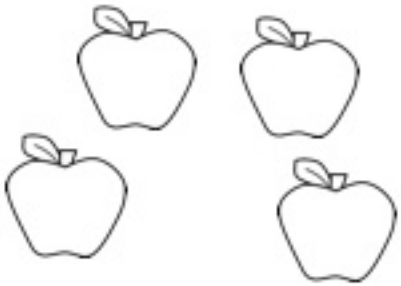 2 3 4
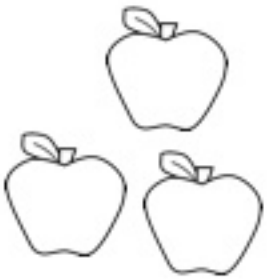 1 2 3	0 1 2	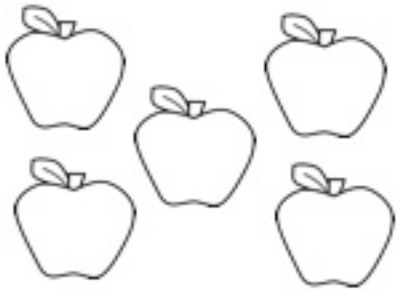 4 5 3

Numbers 0 to 5

© Kool Kinder